correction fiche 1

Nombres et quantités : de 0 à 80

1

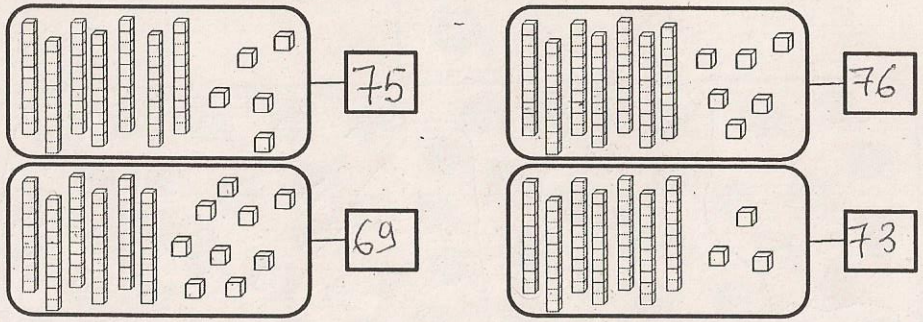

Complète avec le bon nombre :

2

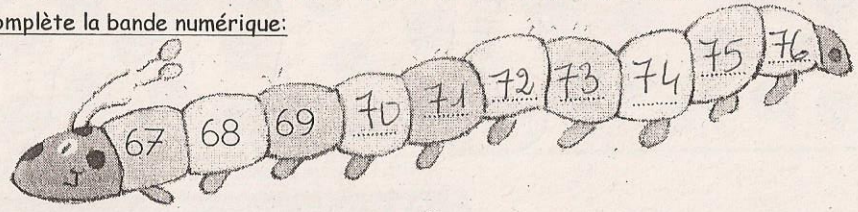

Complète la bande numérique:

Nombres et quantités : de 0 à 80

1 Complète les cases grises du tableau des nombres

	31			34			37		
40		42				46			49
		52				56			
60			63		65			68	
	71						77		79

2

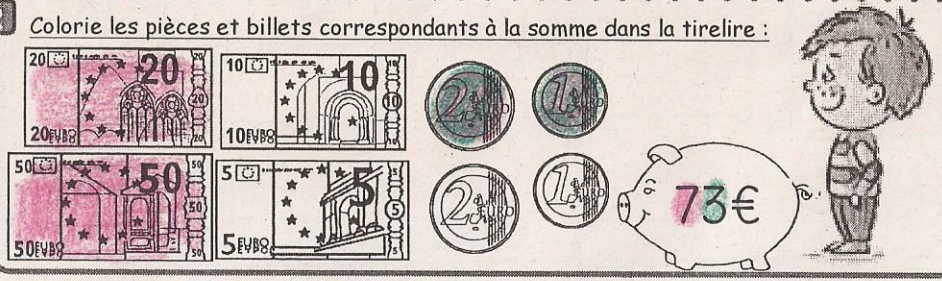

Colorie les pièces et billets correspondants à la somme dans la tirelire :

50+20 = 70

2+1 = 3

Nombres et quantités : de 0 à 80

1

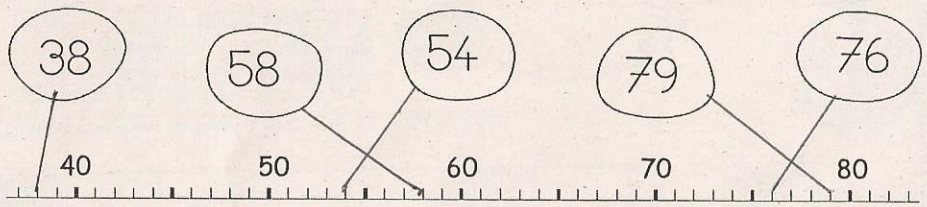

Relie les nombres à leur place sur la droite graduée

2

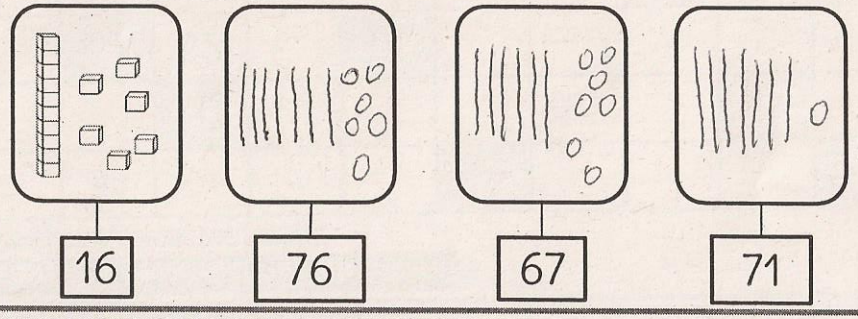

Dessine le nombre en barres

Nombres et quantités : de 0 à 80

1

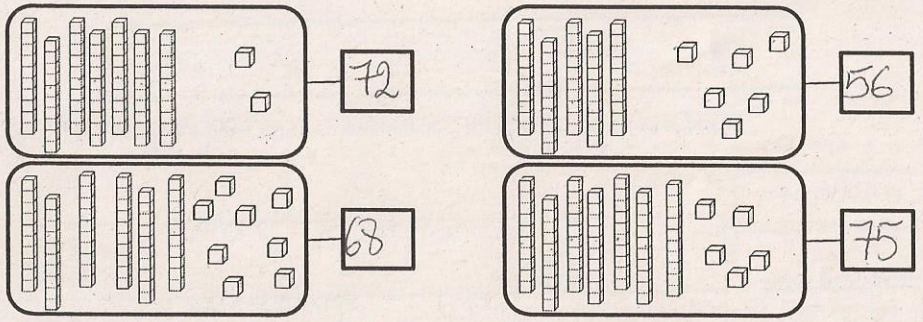

Complète avec le bon nombre :

2

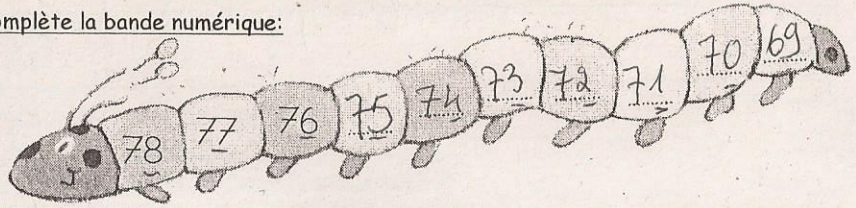

Complète la bande numérique: